Algebra 1: 1.1 Guided Notes – Day 2 **Name** _____ **Period** _____
Understanding Quantities and Their Relationships

Problem 2 – Matching Graphs and Scenarios

Scenario	Function Family	Sketch of the Mathematical Model Label the x- and y-axes with the quantity and unit measure.	Graphical Behavior	
			Increasing, Decreasing, Constant, or Combination?	Absolute Minimum or Absolute Maximum?
		Graph A 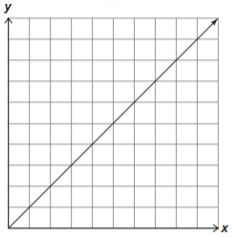		
		Graph B 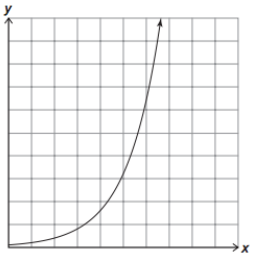		
		Graph C 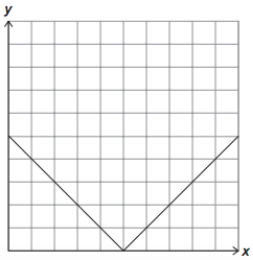		
		Graph D 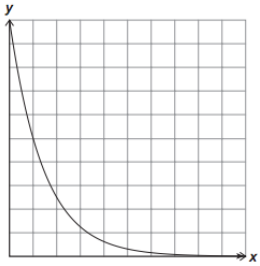		

		Graph E 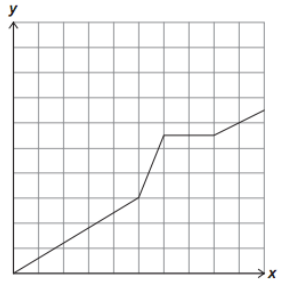		
		Graph F 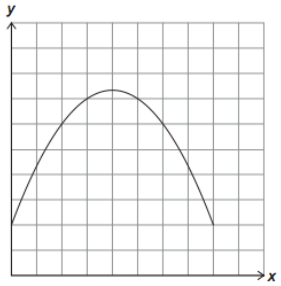		
		Graph G 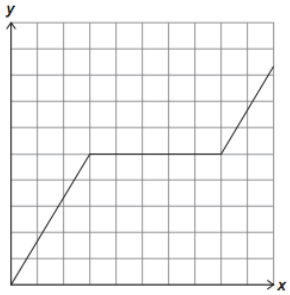		
		Graph H 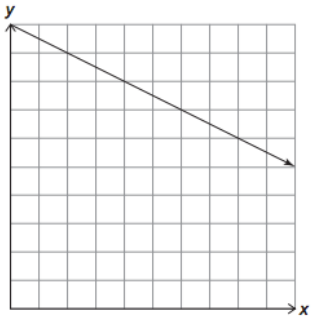		